Tafelmethode met

STOPLICHTKAARTJES

Digitaal sommen flitsen – sommen in de tafel van 10

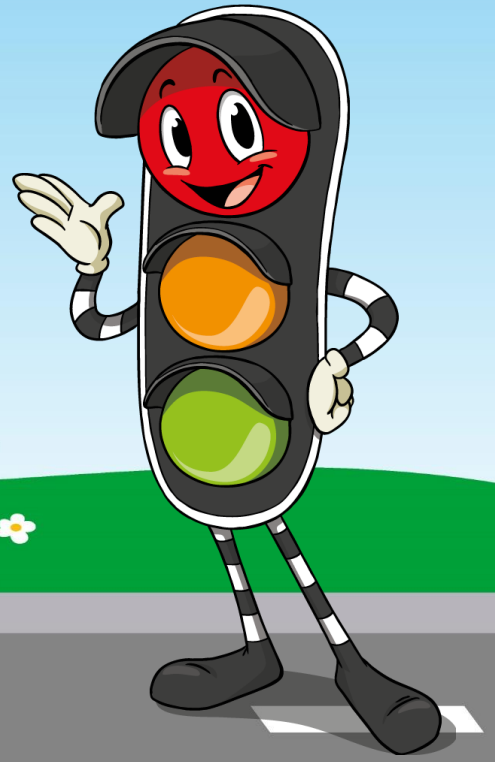

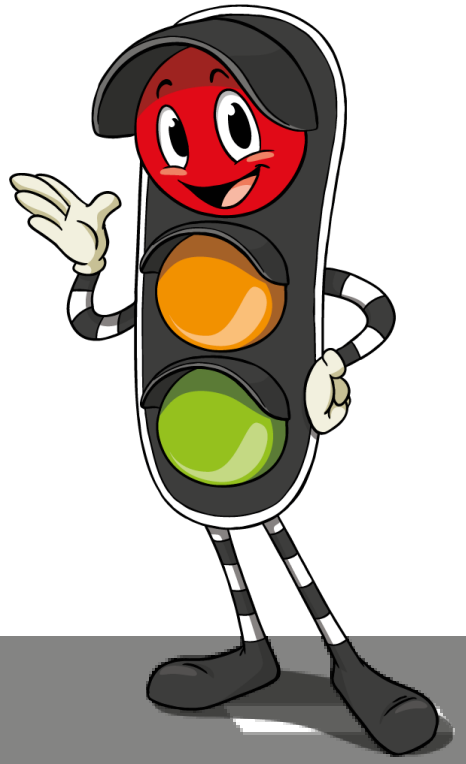

Tafelmethode met stoplichtkaartjes

0 + 10 =

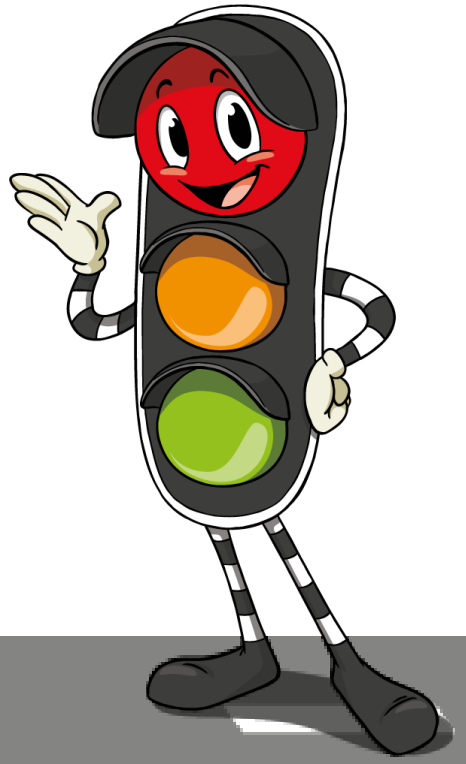

Tafelmethode met stoplichtkaartjes

10 + 10=

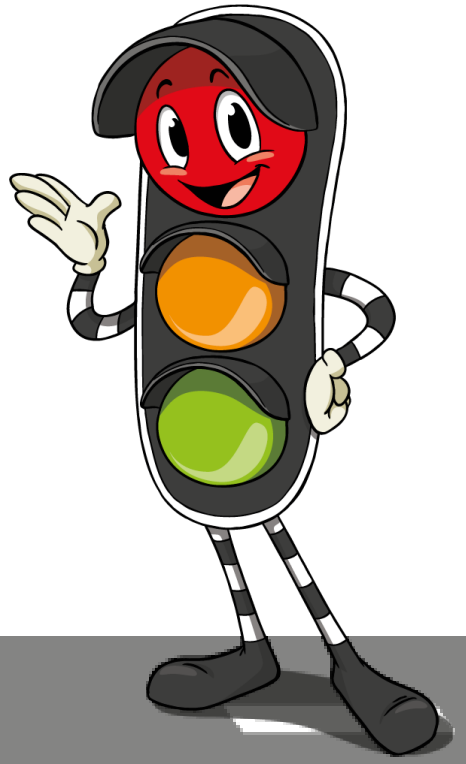

Tafelmethode met stoplichtkaartjes

20 + 10 =

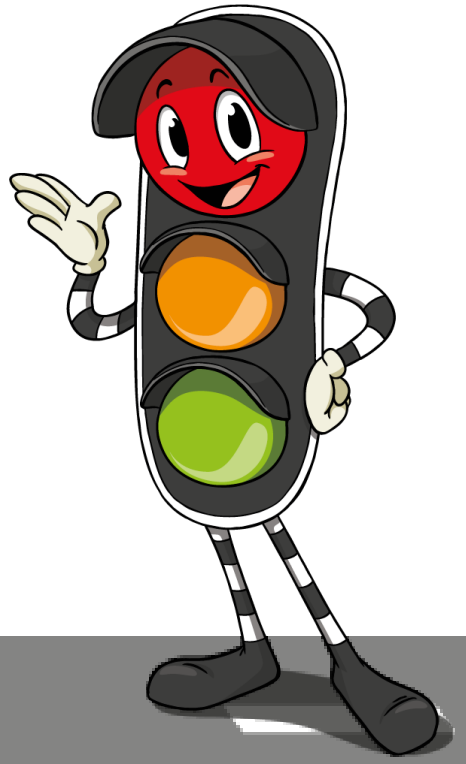

Tafelmethode met stoplichtkaartjes

30 + 10 =

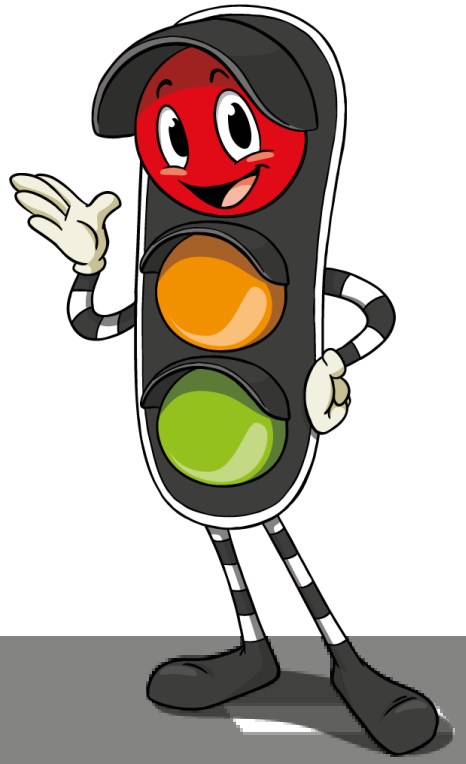

Tafelmethode met stoplichtkaartjes

40 + 10 =

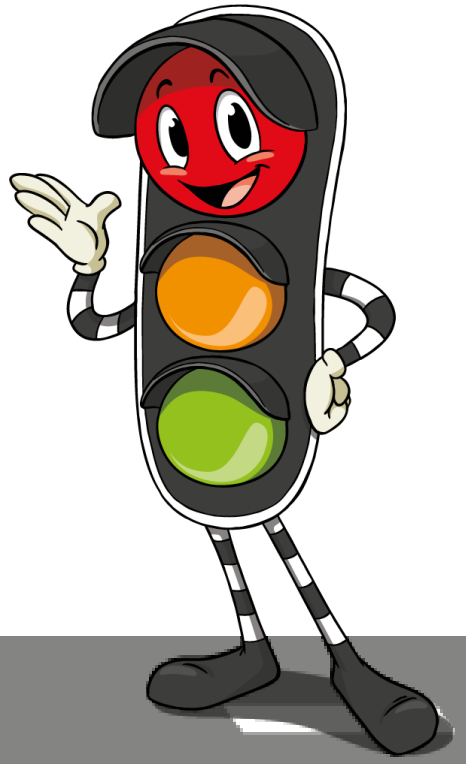

Tafelmethode met stoplichtkaartjes

50 + 10 =

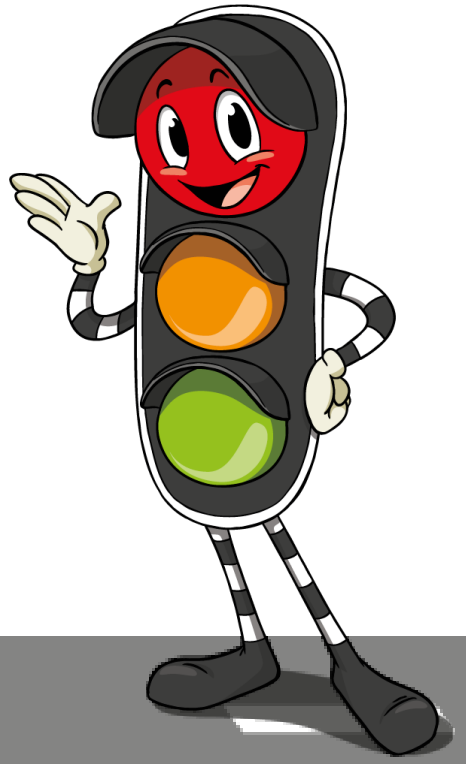

Tafelmethode met
stoplichtkaartjes

60 + 10 =

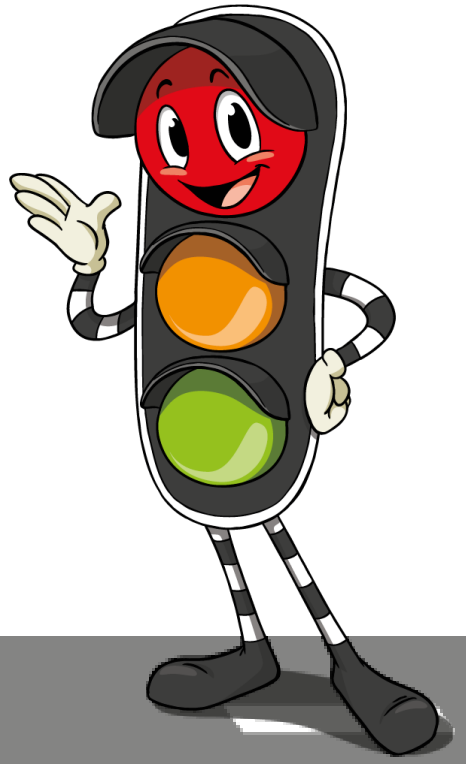

Tafelmethode met stoplichtkaartjes

70 + 10 =

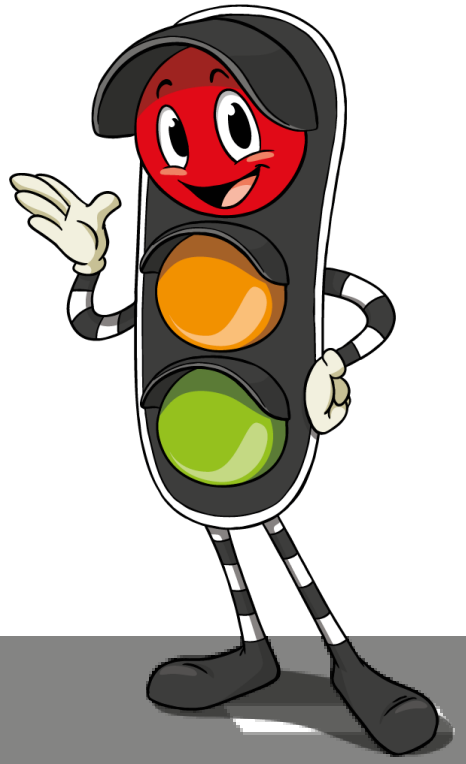

Tafelmethode met stoplichtkaartjes

80 + 10 =

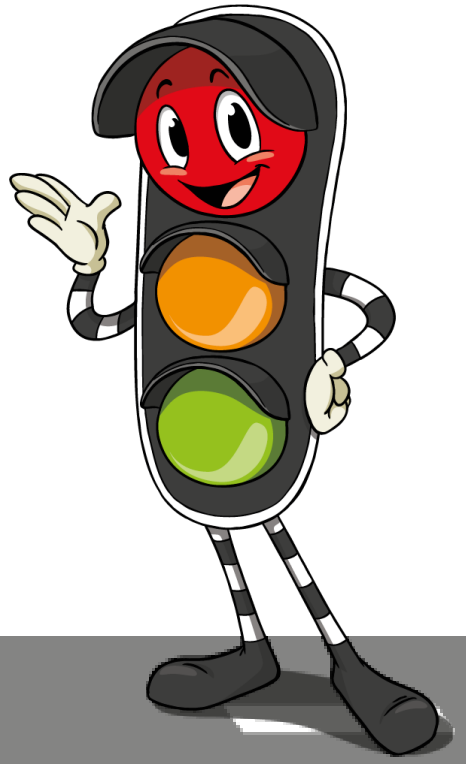

Tafelmethode met stoplichtkaartjes

90 + 10 =

Tafelmethode met stoplichtkaartjes

100 - 10 =

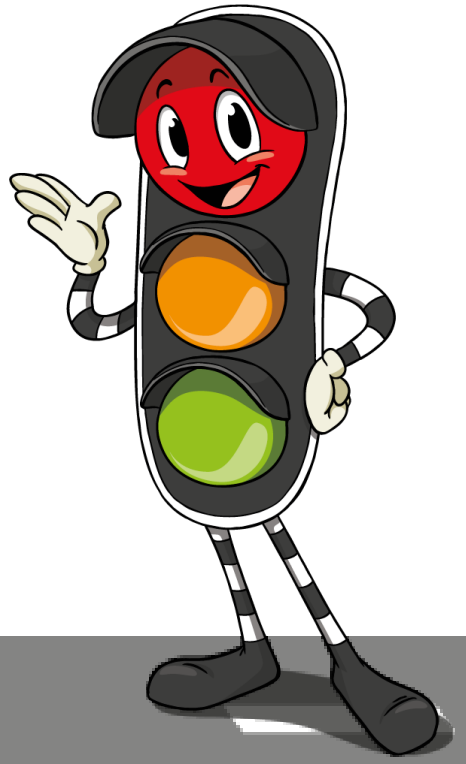

Tafelmethode met
stoplichtkaartjes

90 - 10 =

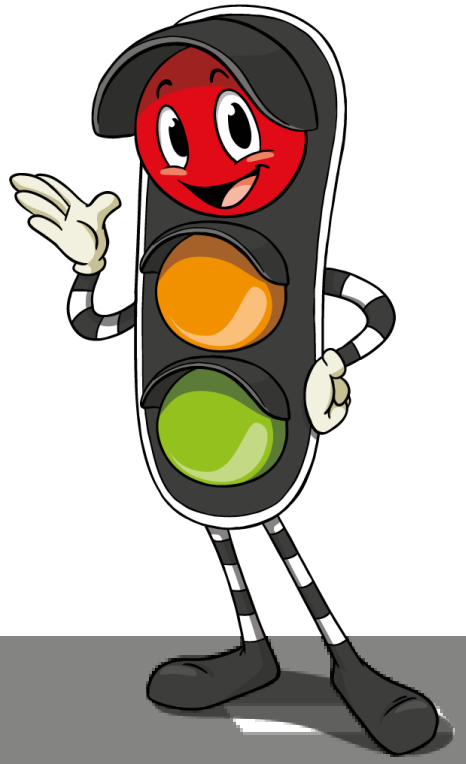

Tafelmethode met
stoplichtkaartjes

80 - 10 =

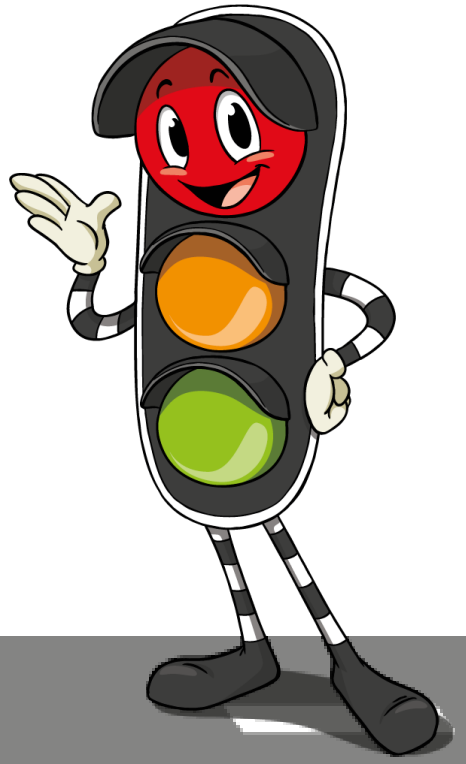

Tafelmethode met stoplichtkaartjes

70 - 10 =

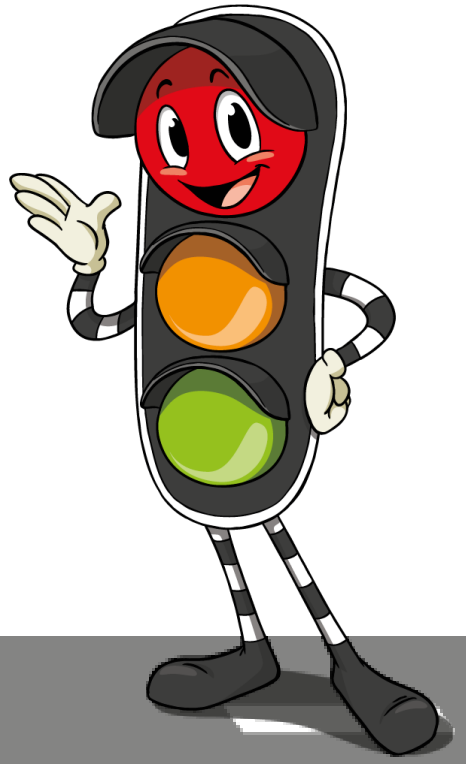

Tafelmethode met stoplichtkaartjes

60 - 10 =

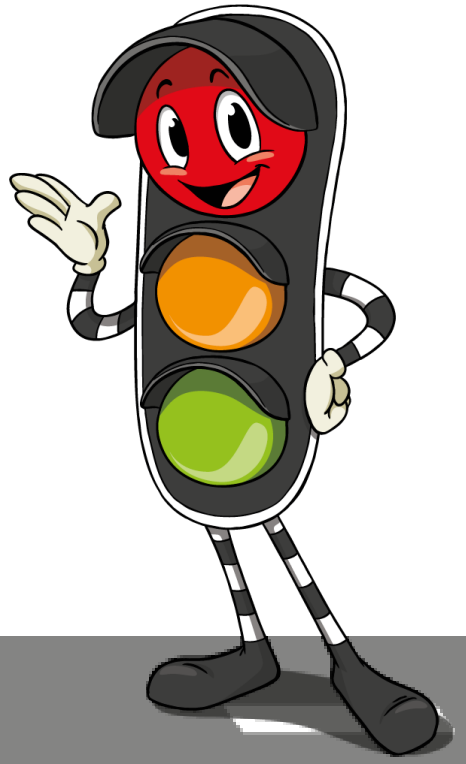

Tafelmethode met stoplichtkaartjes

50 - 10 =

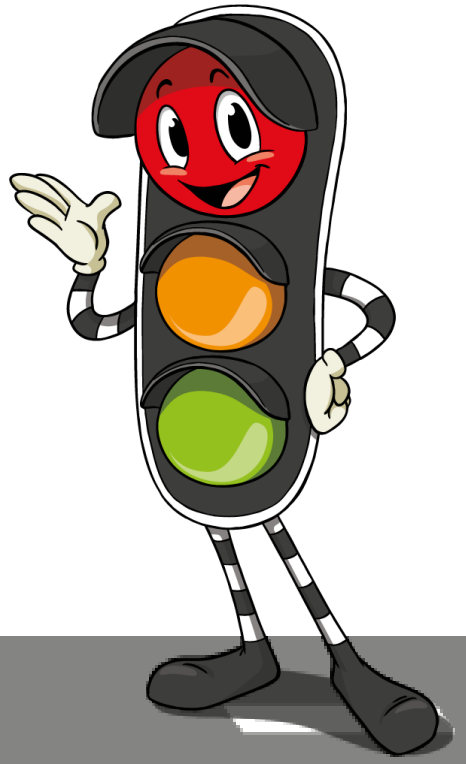

Tafelmethode met stoplichtkaartjes

40 - 10 =

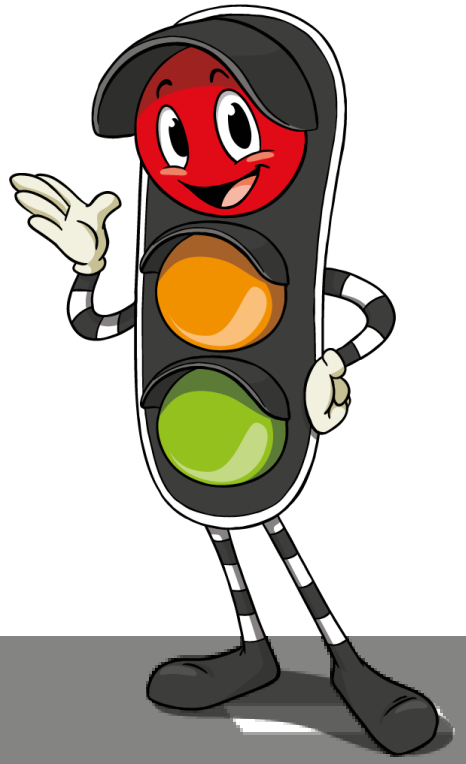

Tafelmethode met stoplichtkaartjes

30 - 10 =

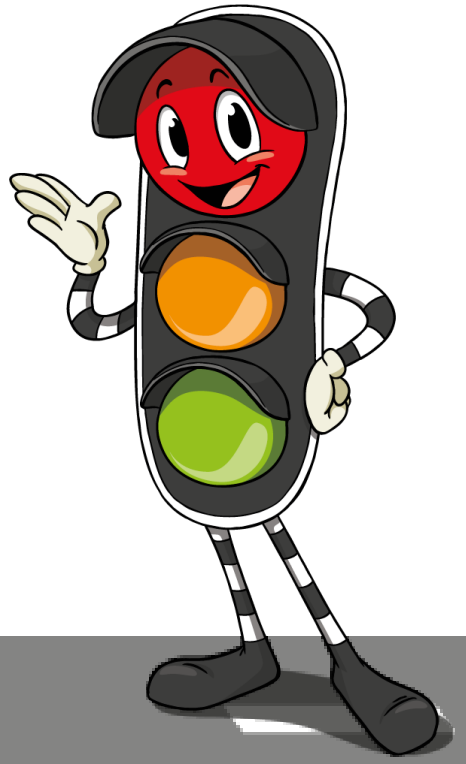

Tafelmethode met stoplichtkaartjes

20 - 10 =

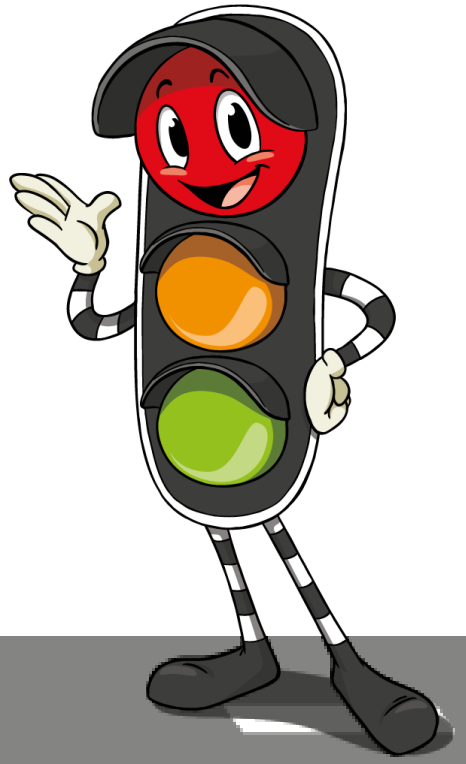

Tafelmethode met stoplichtkaartjes

10 - 10 =

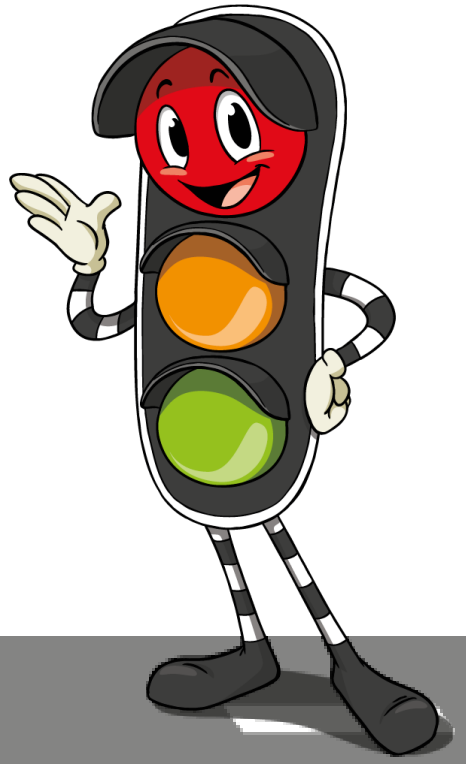

Tafelmethode met stoplichtkaartjes

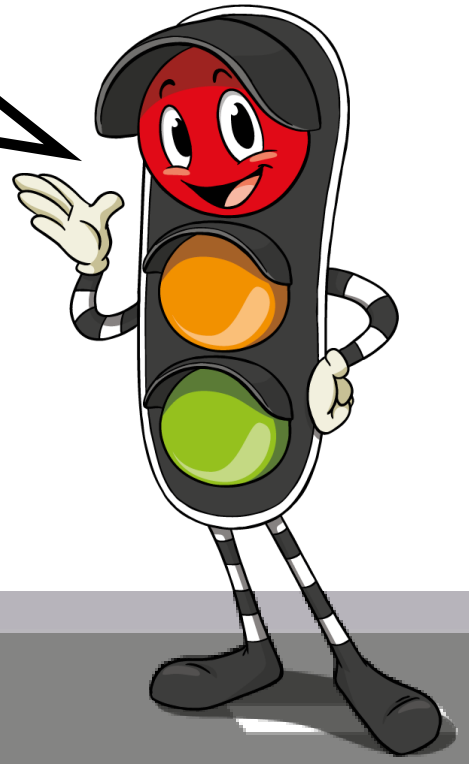

Nu door elkaar!

Tafelmethode met stoplichtkaartjes

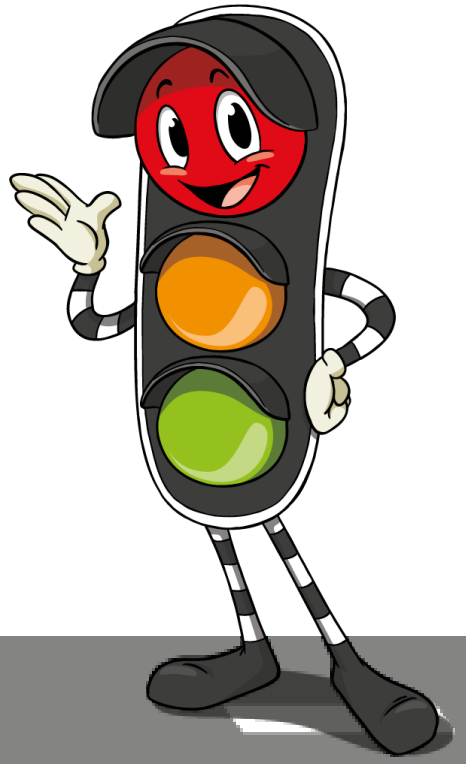

0 + 10 =

Tafelmethode met stoplichtkaartjes

50 - 10 =

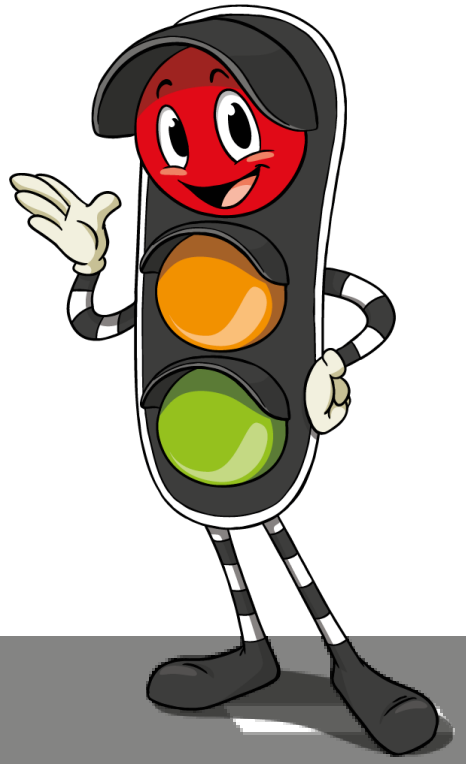

Tafelmethode met stoplichtkaartjes

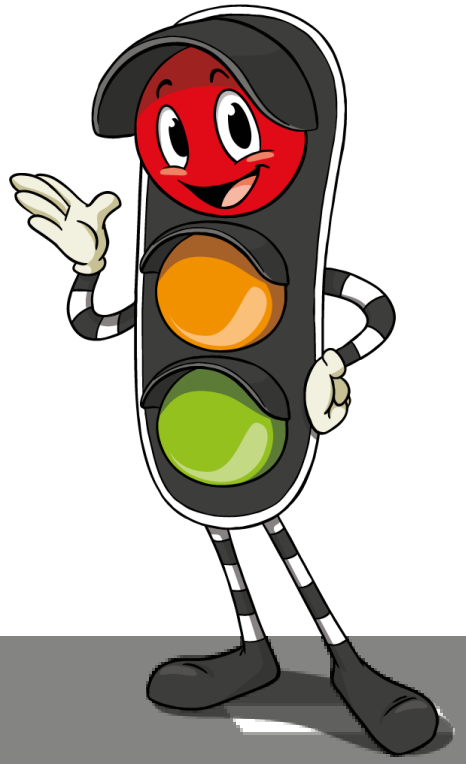

10 + 10=

Tafelmethode met stoplichtkaartjes

70 - 10 =

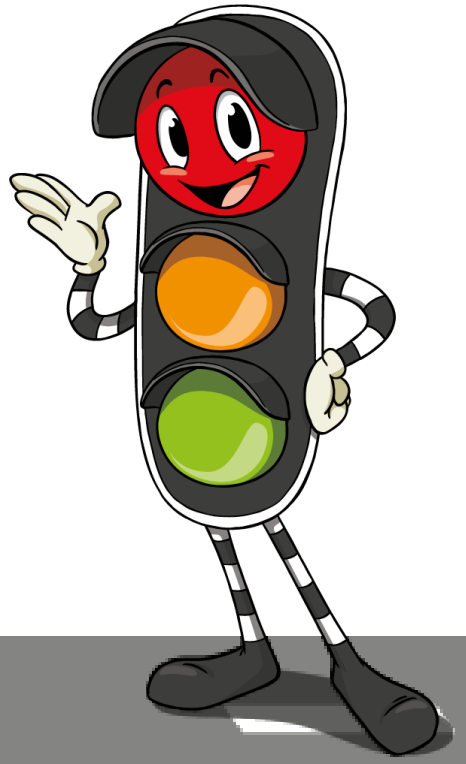

Tafelmethode met stoplichtkaartjes

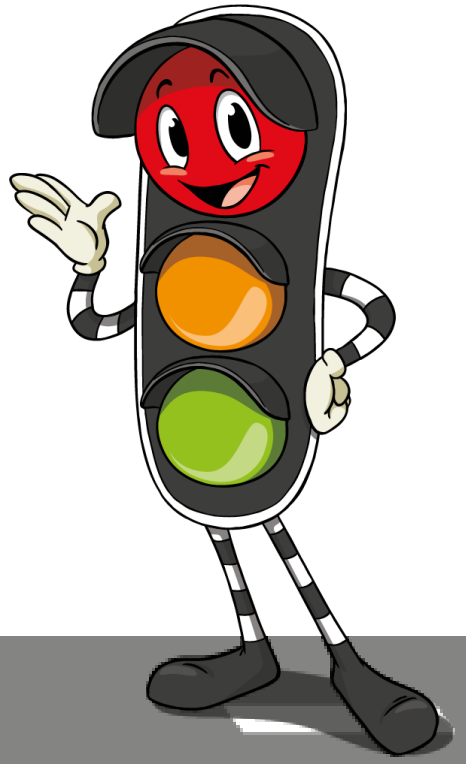

20 + 10 =

Tafelmethode met stoplichtkaartjes

50 + 10 =

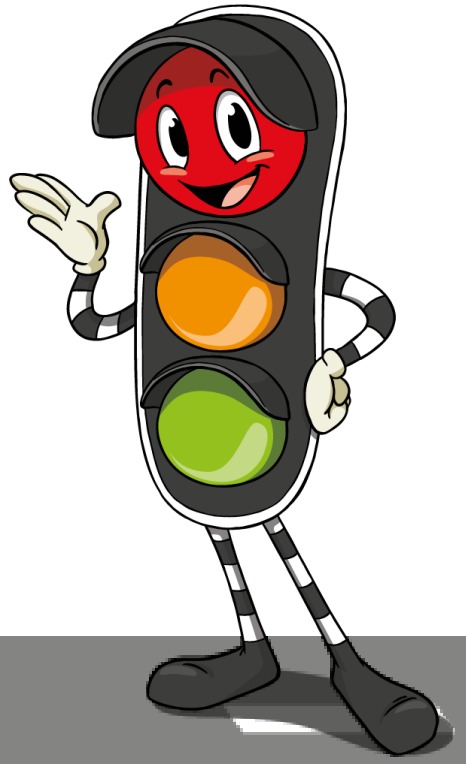

Tafelmethode met stoplichtkaartjes

10 - 10 =

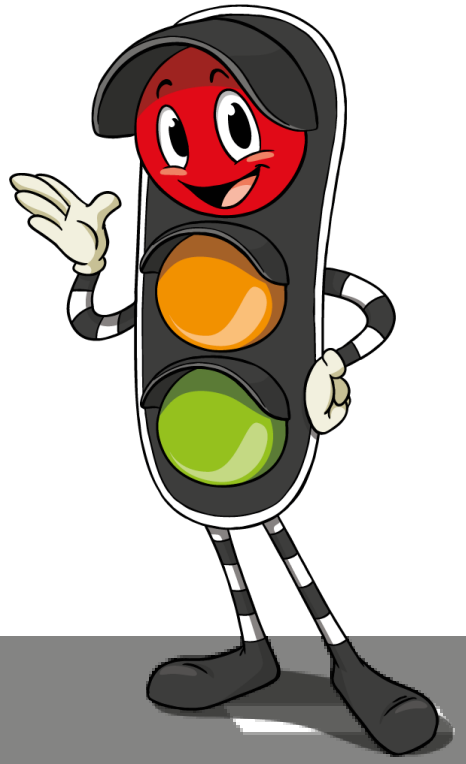

Tafelmethode met stoplichtkaartjes

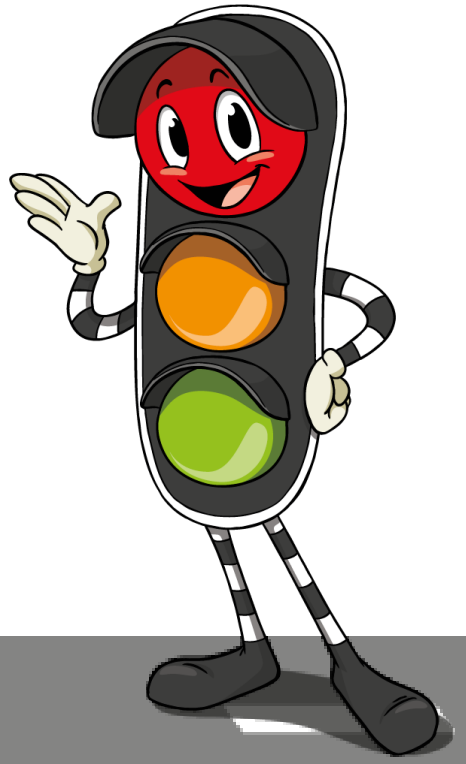

30 + 10 =

Tafelmethode met stoplichtkaartjes

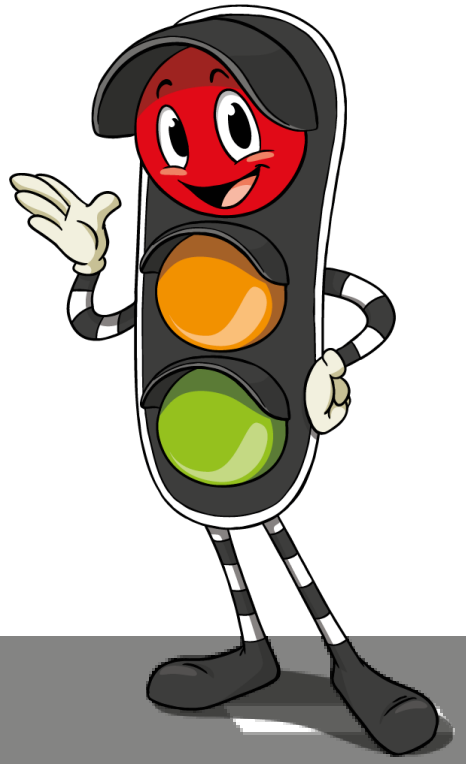

0 + 10 =

Tafelmethode met stoplichtkaartjes

40 - 10 =

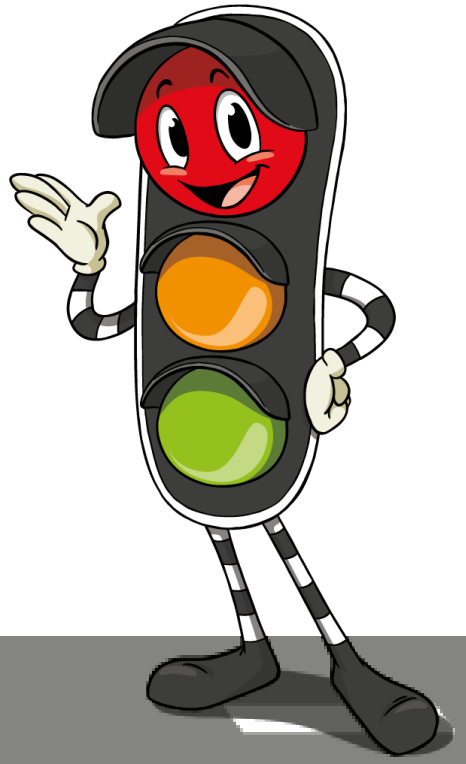

Tafelmethode met stoplichtkaartjes

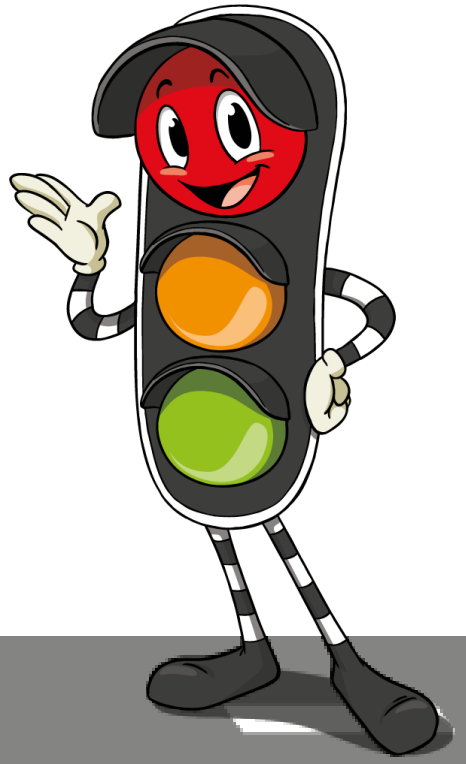

10 + 10=

Tafelmethode met stoplichtkaartjes

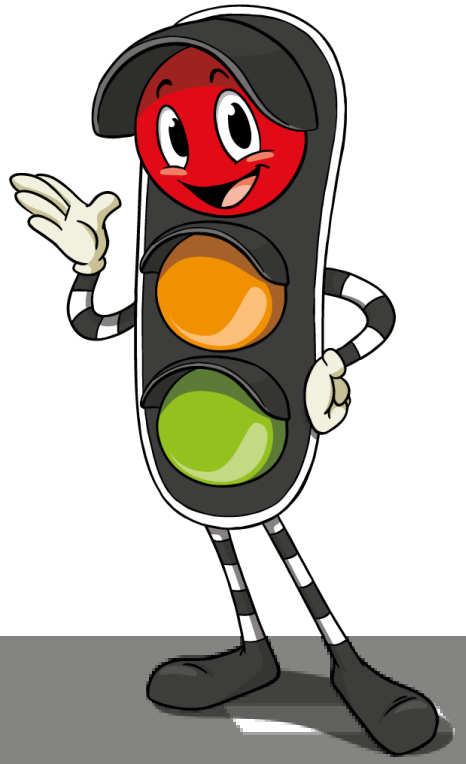

20 + 10 =

Tafelmethode met stoplichtkaartjes

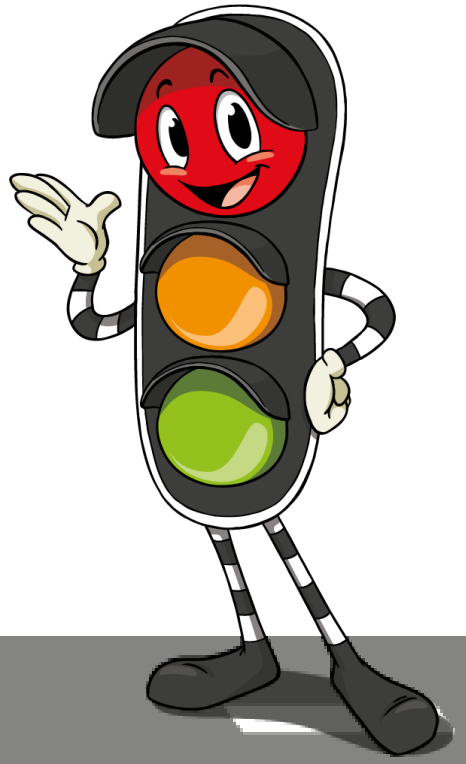

30 + 10 =

Tafelmethode met stoplichtkaartjes

60 - 10 =

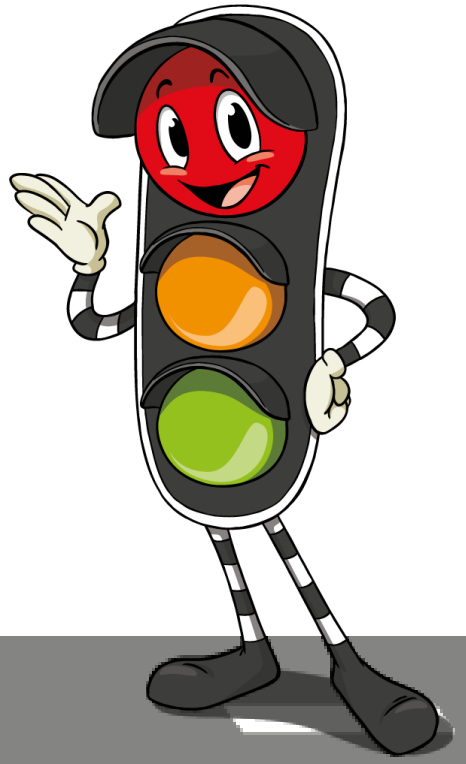

Tafelmethode met stoplichtkaartjes

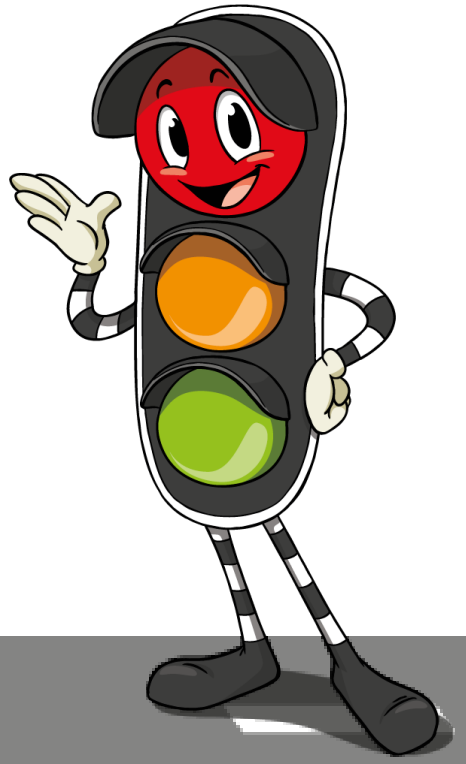

40 + 10 =

Tafelmethode met stoplichtkaartjes

20 - 10 =

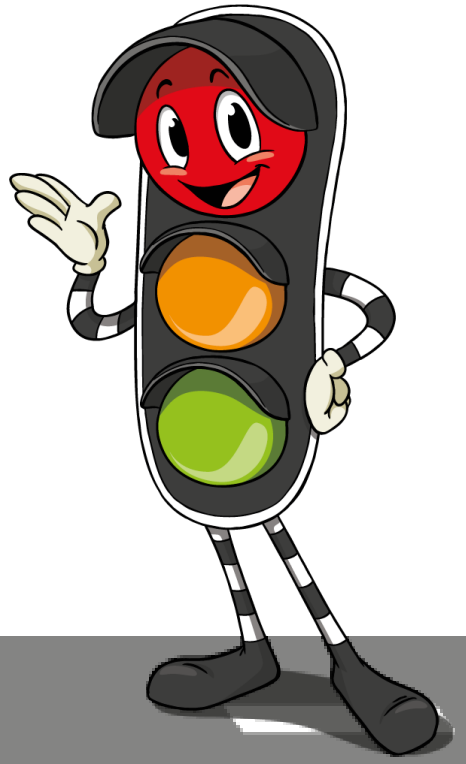

Tafelmethode met stoplichtkaartjes

50 + 10 =

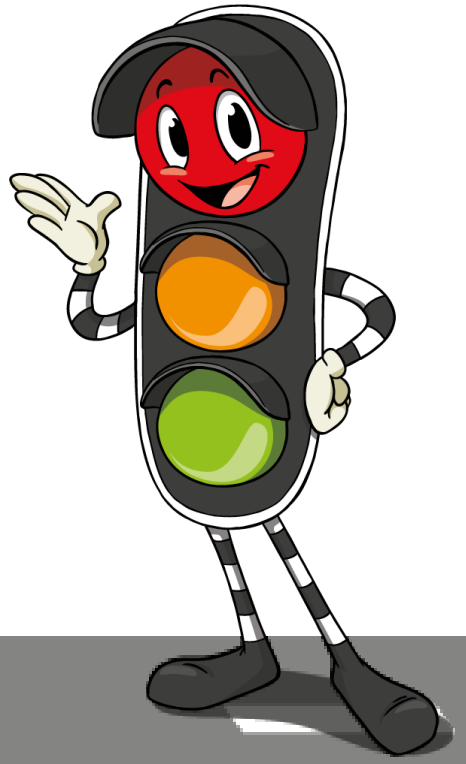

Tafelmethode met
stoplichtkaartjes

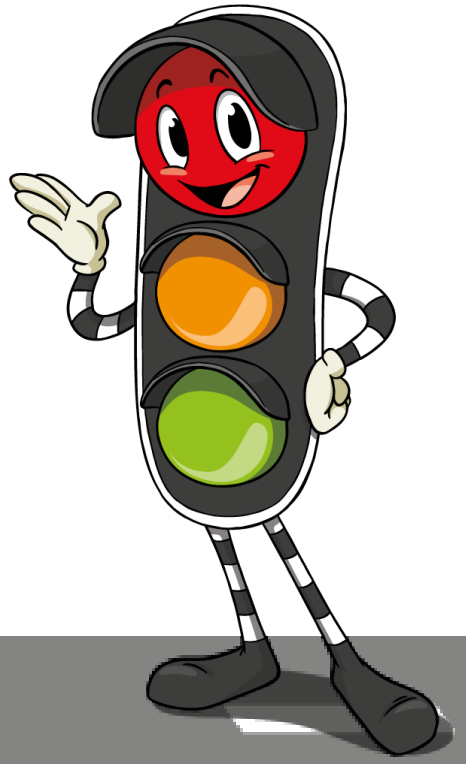

60 + 10 =

Tafelmethode met stoplichtkaartjes

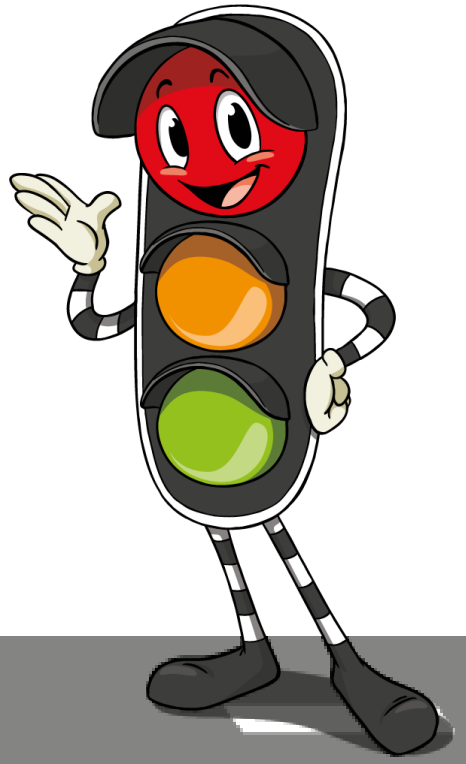

70 + 10 =

Tafelmethode met
stoplichtkaartjes

80 - 10 =

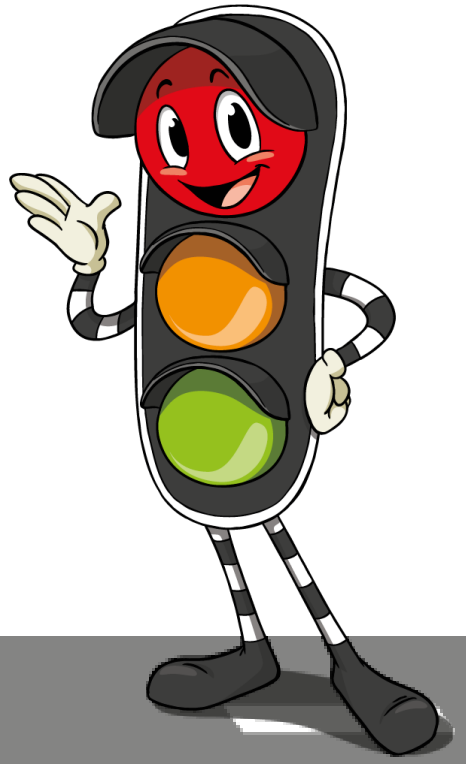

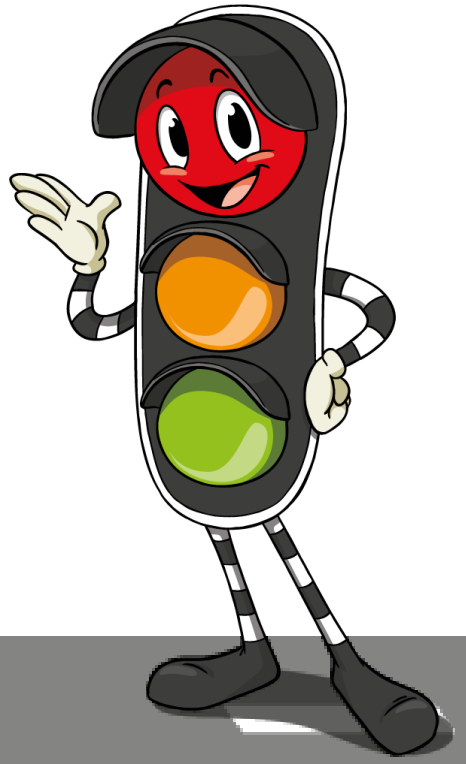

Tafelmethode met stoplichtkaartjes

90 + 10 =

Tafelmethode met stoplichtkaartjes

100 - 10 =

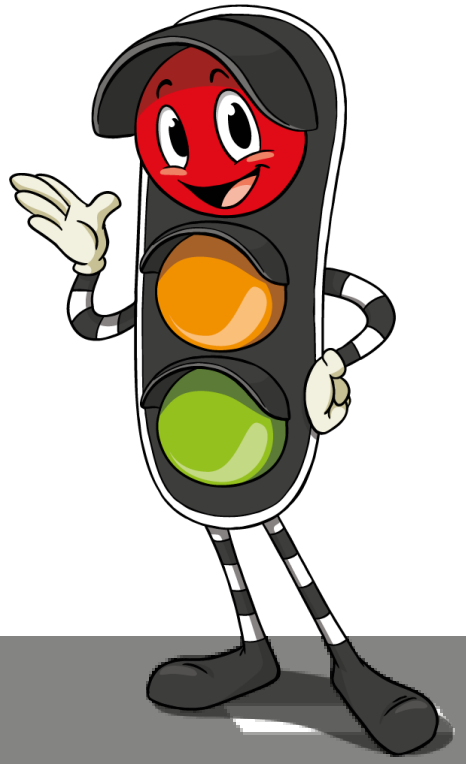

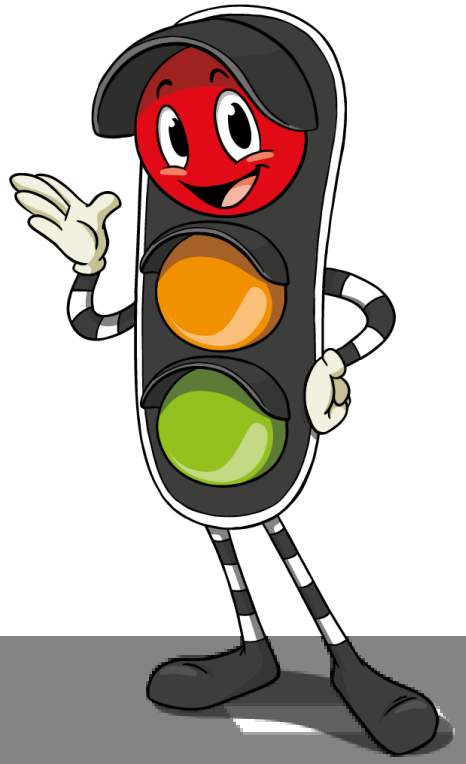

Tafelmethode met stoplichtkaartjes

80 + 10 =

Tafelmethode met
stoplichtkaartjes

90 - 10 =

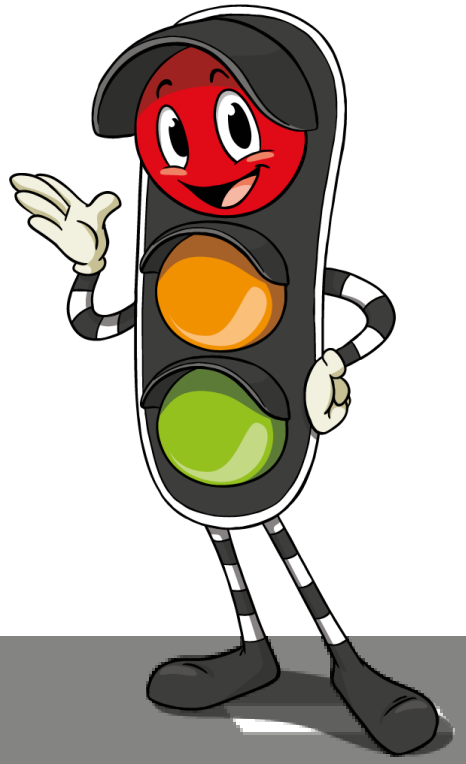

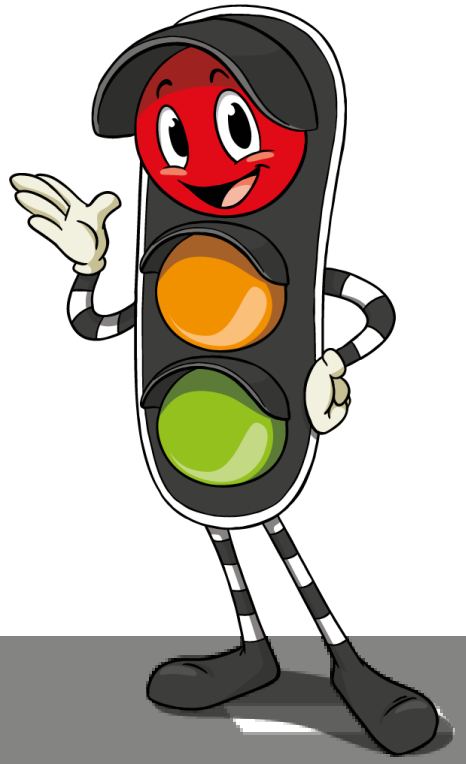

Tafelmethode met
stoplichtkaartjes

60 + 10 =

Tafelmethode met stoplichtkaartjes

100 - 10 =

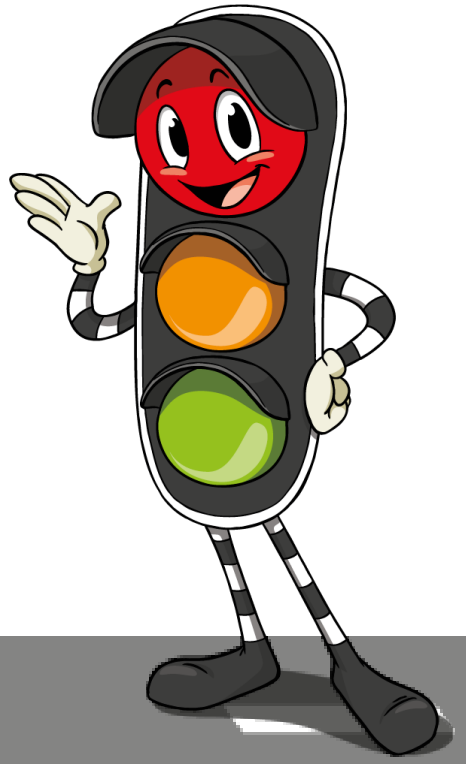

Tafelmethode met
stoplichtkaartjes

80 - 10 =

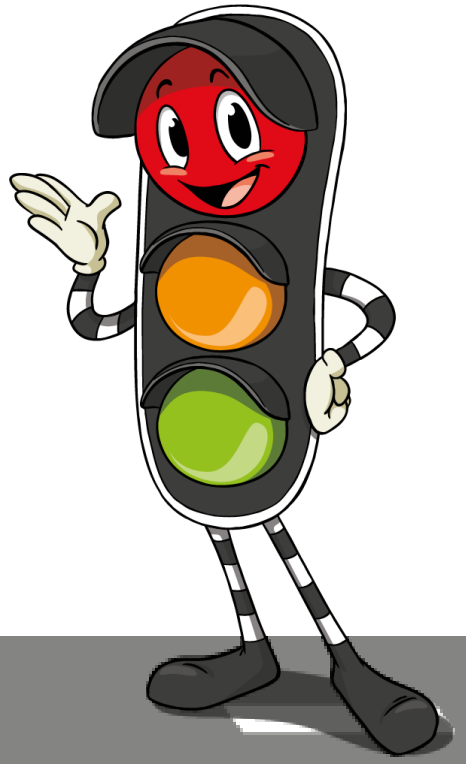

Tafelmethode met stoplichtkaartjes

70 - 10 =

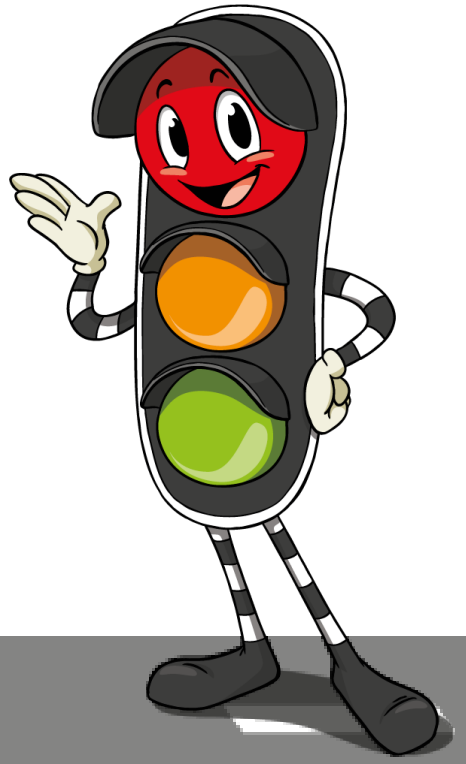

Tafelmethode met stoplichtkaartjes

60 - 10 =

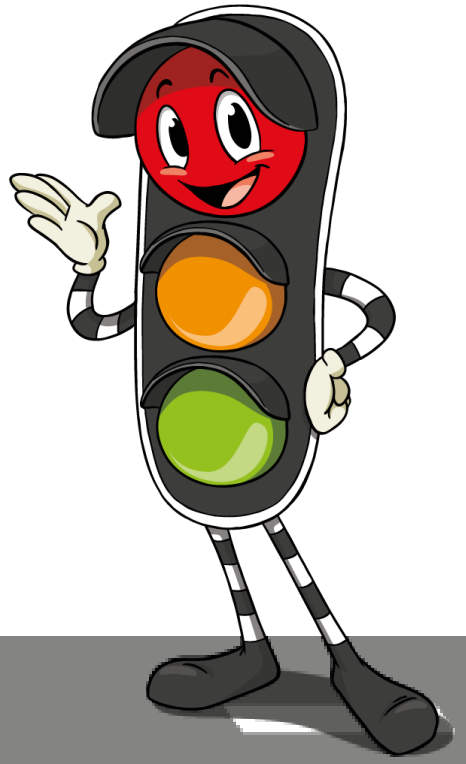

Tafelmethode met stoplichtkaartjes

40 - 10 =

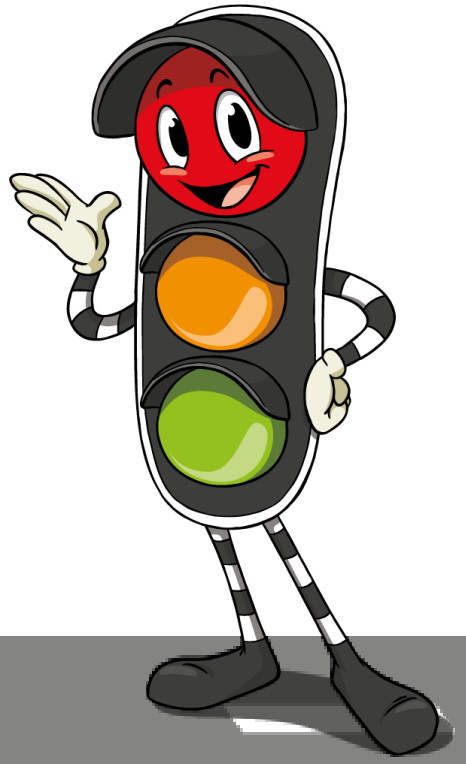

Tafelmethode met stoplichtkaartjes

30 - 10 =

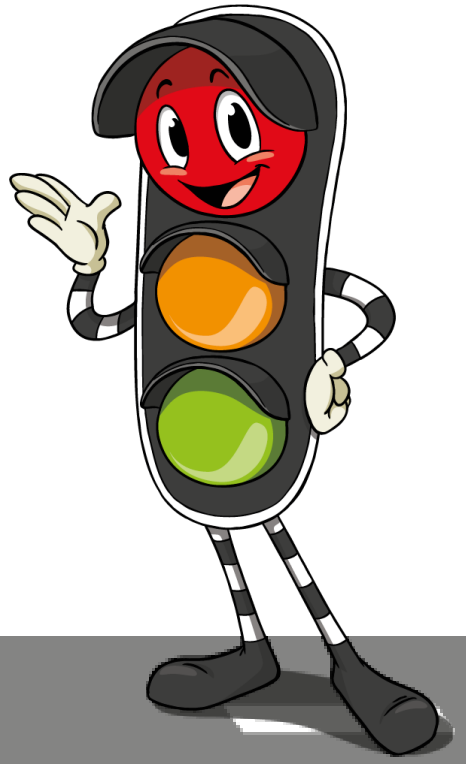

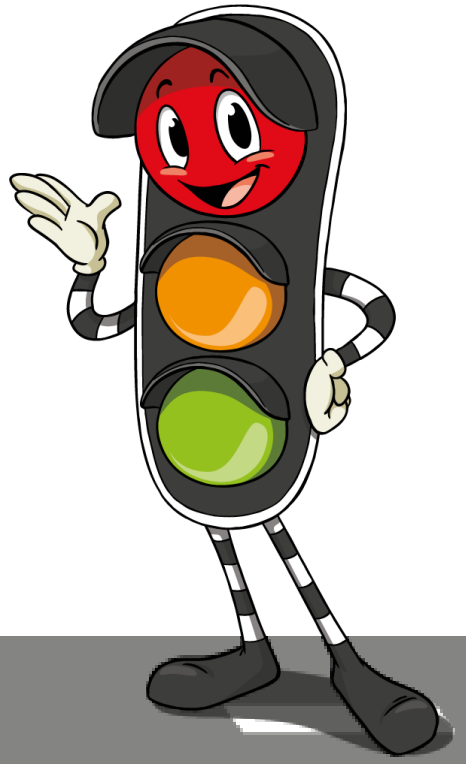

Tafelmethode met stoplichtkaartjes

70 + 10 =

Tafelmethode met stoplichtkaartjes

20 - 10 =

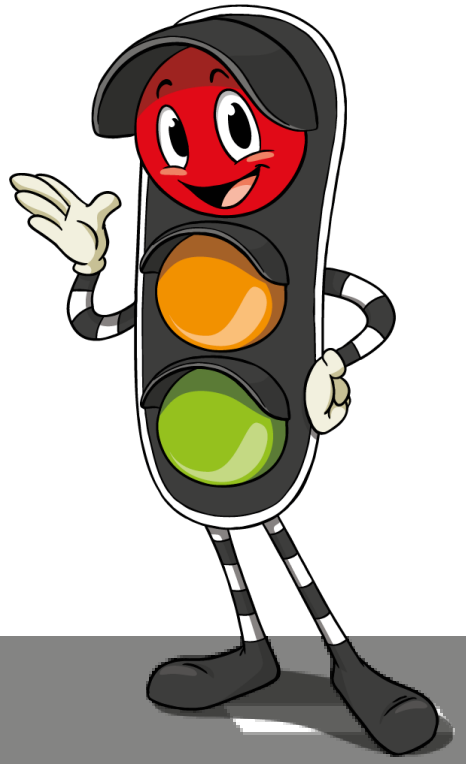

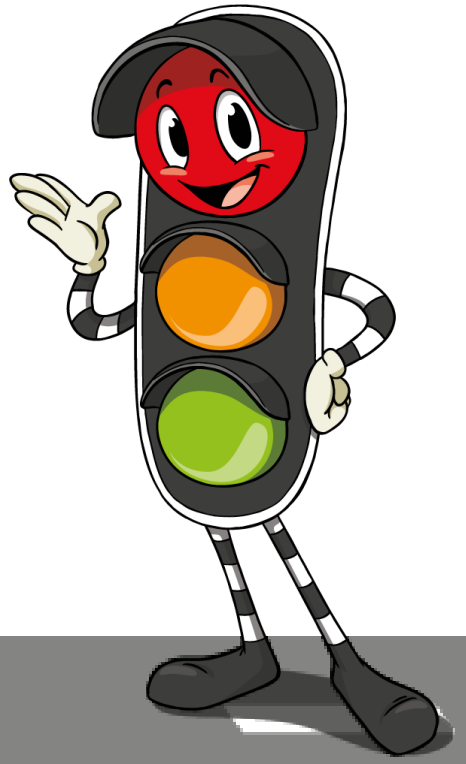

Tafelmethode met stoplichtkaartjes

40 + 10 =

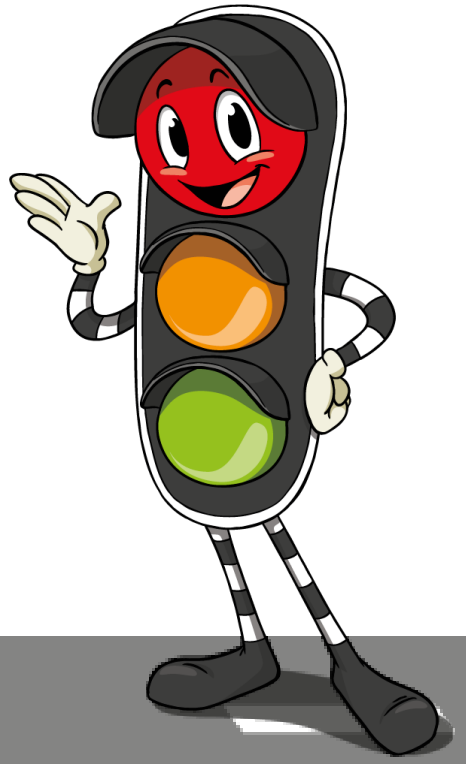

Tafelmethode met stoplichtkaartjes

80 + 10 =

Tafelmethode met
stoplichtkaartjes

90 - 10 =

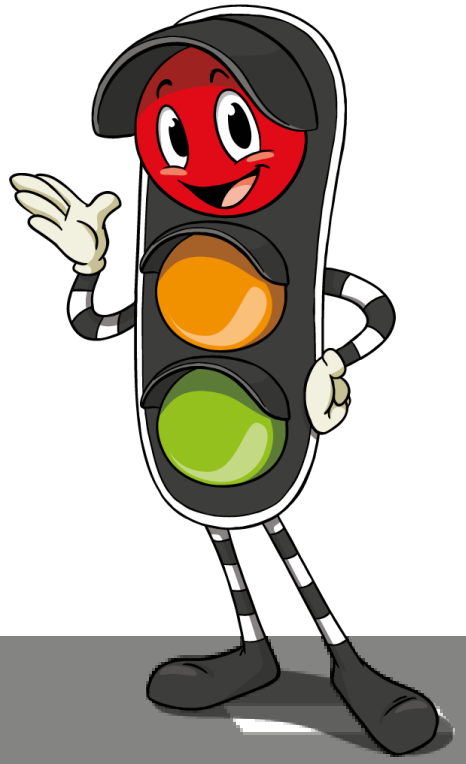

Tafelmethode met stoplichtkaartjes

10 - 10 =

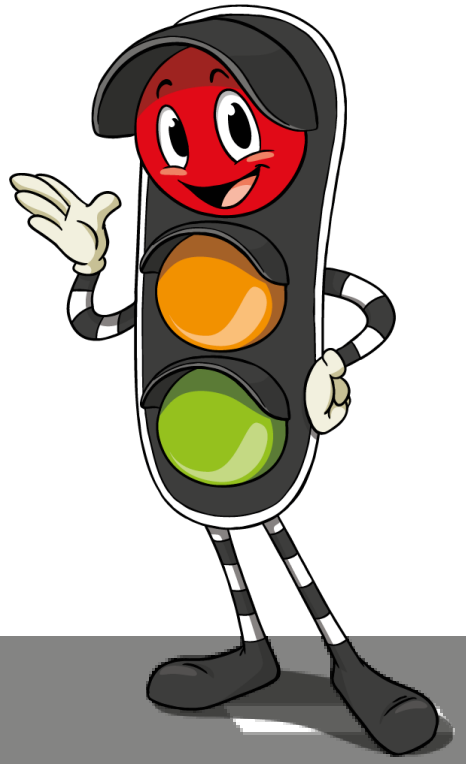

Tafelmethode met stoplichtkaartjes

50 - 10 =

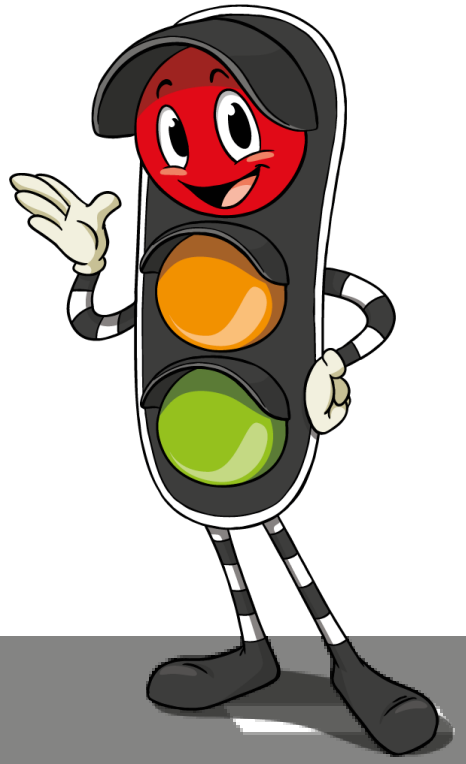

Tafelmethode met stoplichtkaartjes

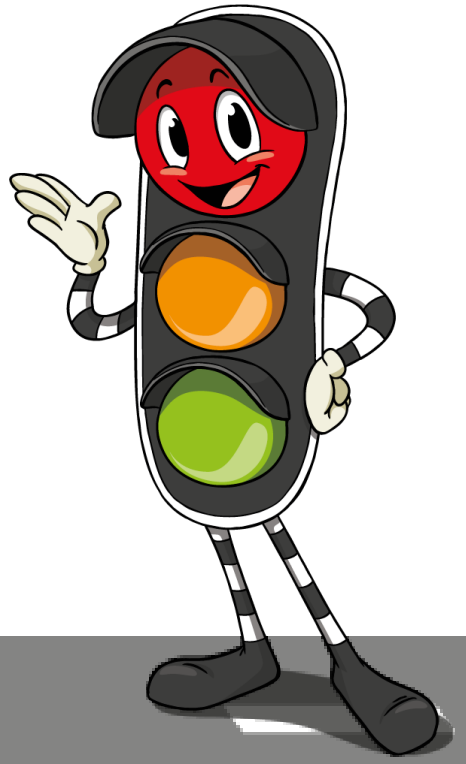

90 + 10 =

Tafelmethode met stoplichtkaartjes

30 - 10 =

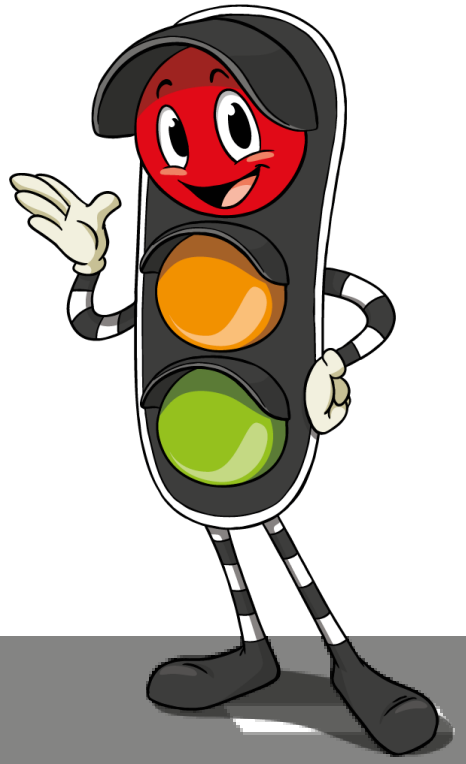

Tafelmethode met stoplichtkaartjes

Klaar! Oefen je binnenkort weer?

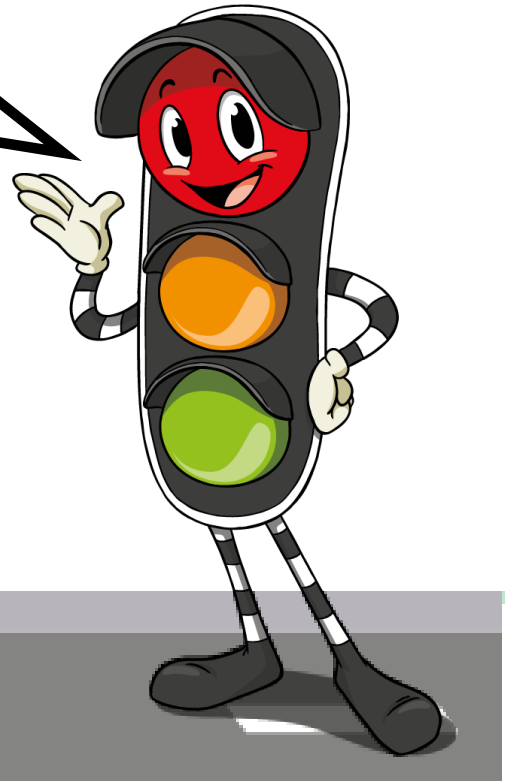